NAME DATE PERIOD

Curated Practice Problem Set

Unit 3 Lesson 3 Cumulative Practice Problems

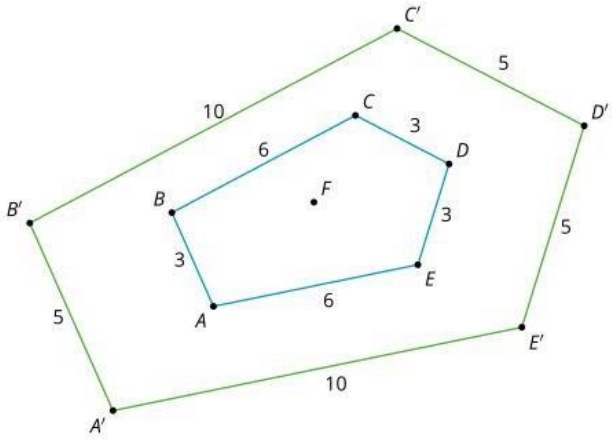

1 Pentagon $A'B'C'D'E'$ is the image of pentagon $ABCDE$ after a dilation centered at F. What is the scale factor of this dilation?

2. A polygon has perimeter 12 units. It is dilated with a scale factor of $\frac{3}{4}$. What is the perimeter of its image?

   A. 9 units

   B. 12 units

   C. 16 units

   D. It cannot be determined.

3. Triangle ABC is taken to triangle $A'B'C'$ by a dilation. Which of these scale factors for the dilation would result in an image that was *larger* than the original figure?

   A. $\frac{3}{5}$

   B. $\frac{13}{17}$

   C. 1

   D. $\frac{4}{3}$

© 2019 by Illustrative Mathematics

NAME DATE PERIOD

4.

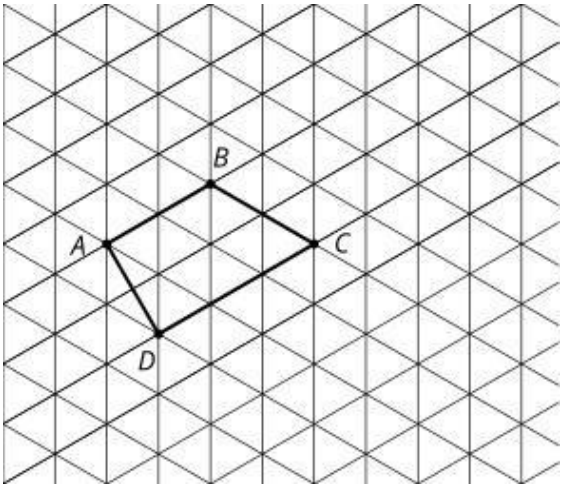

Dilate quadrilateral *ABCD* using center *D* and scale factor 2.

(From Unit 3, Lesson 2.)

5.

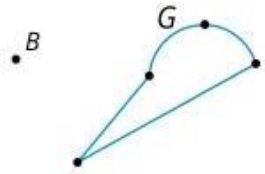

Dilate Figure *G* using center *B* and scale factor 3.

(From Unit 3, Lesson 2.)

© 2019 by Illustrative Mathematics

NAME DATE PERIOD

6.

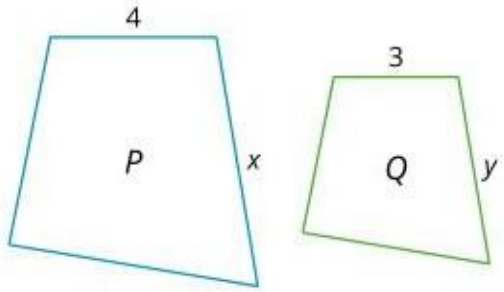

Polygon Q is a scaled copy of Polygon P.

The value of x is 6, what is the scale factor?

A. $\frac{3}{4}$

B. $\frac{4}{3}$

C. 3

D. 4

(From Unit 3, Lesson 1.)

7.

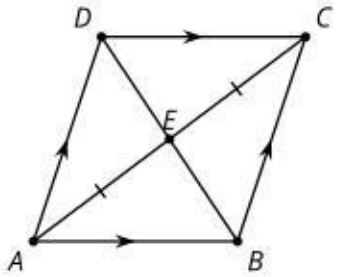

Prove that segment AD is congruent to segment BC.

(From Unit 2, Lesson 10.)

© 2019 by Illustrative Mathematics