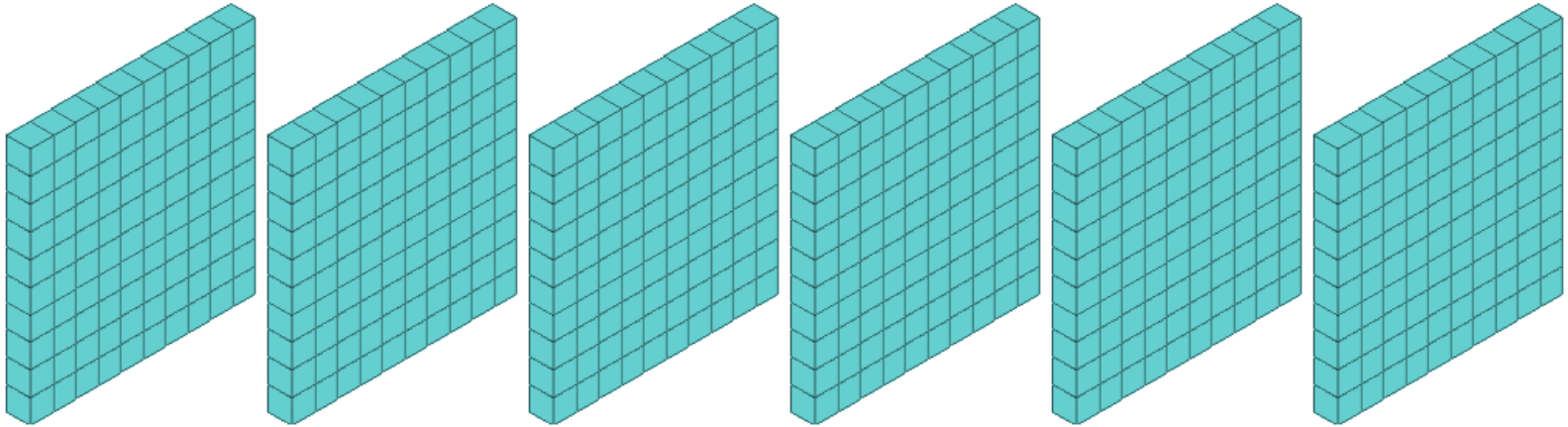

How many tens are equal to 6 hundreds?

LEARNZILLION

In this lesson you will learn how to identify equal number of ones, tens, and hundreds by using number models.

LEARNZILLION

Let's Review

Our number system is made of 10 digits.

0, 1, 2, 3, 4, 5, 6, 7, 8, and 9

Each digit has its own place value in a number.

LEARNZILLION

Let's Review

Base Ten Blocks

Hundreds

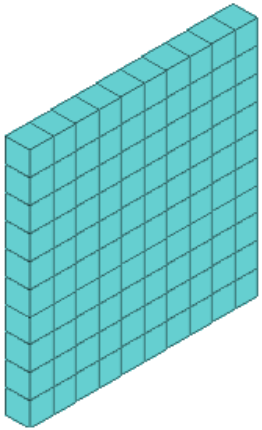

Tens

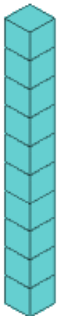

Ones

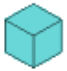

LEARNZILLION

Core Lesson

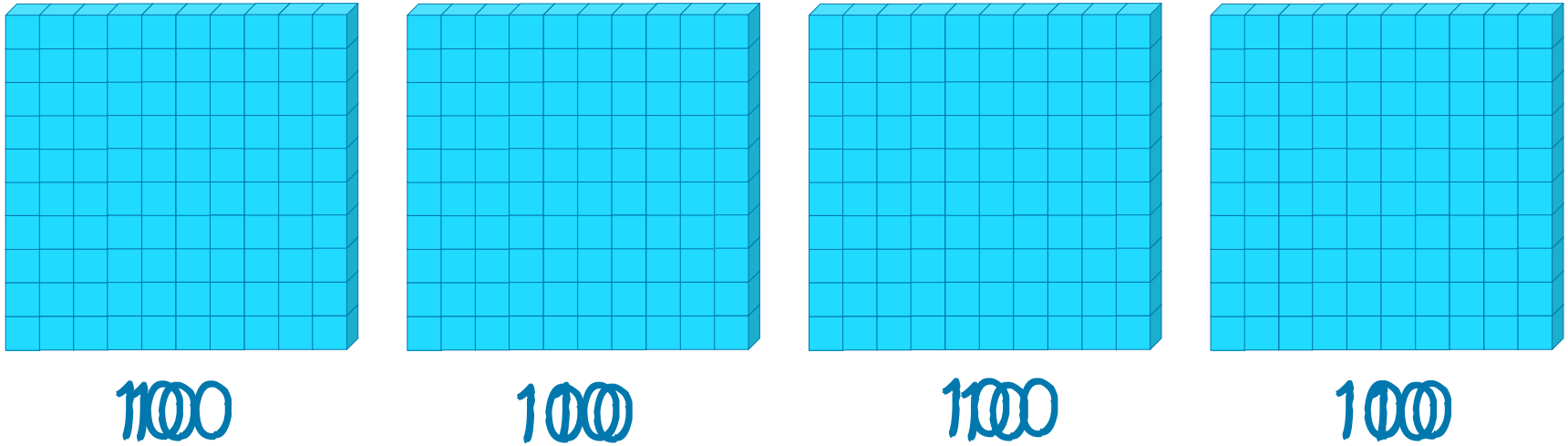

4 hundreds = 40 tens = 400 ones

LEARNZILLION

Core Lesson

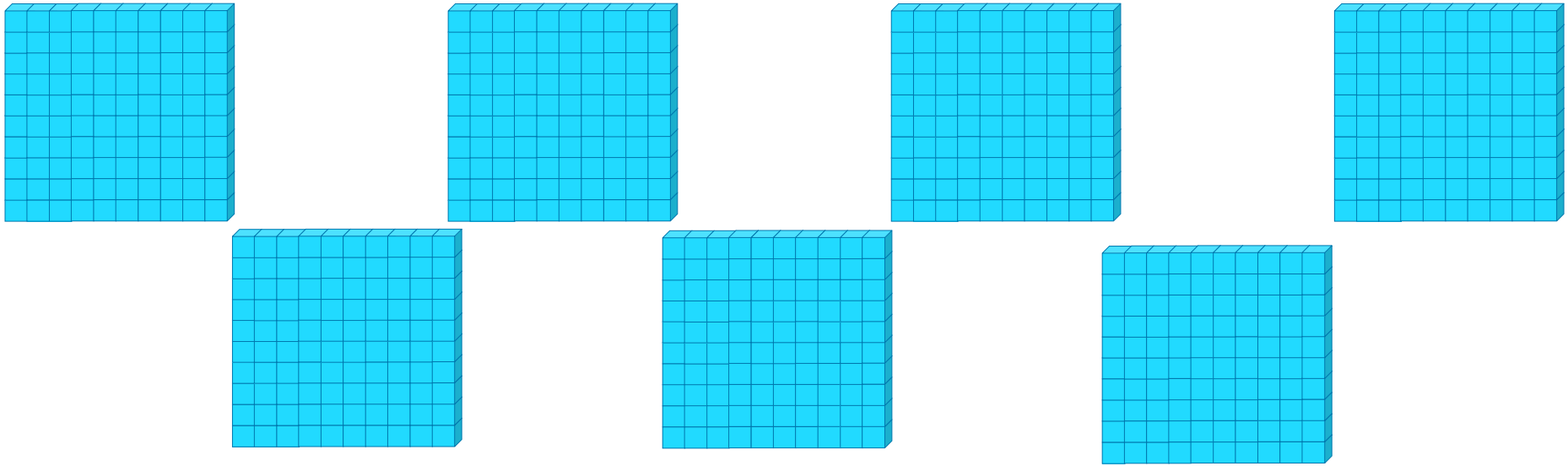

7 hundreds = 70 tens = 700 ones

LEARNZILLION

Core Lesson

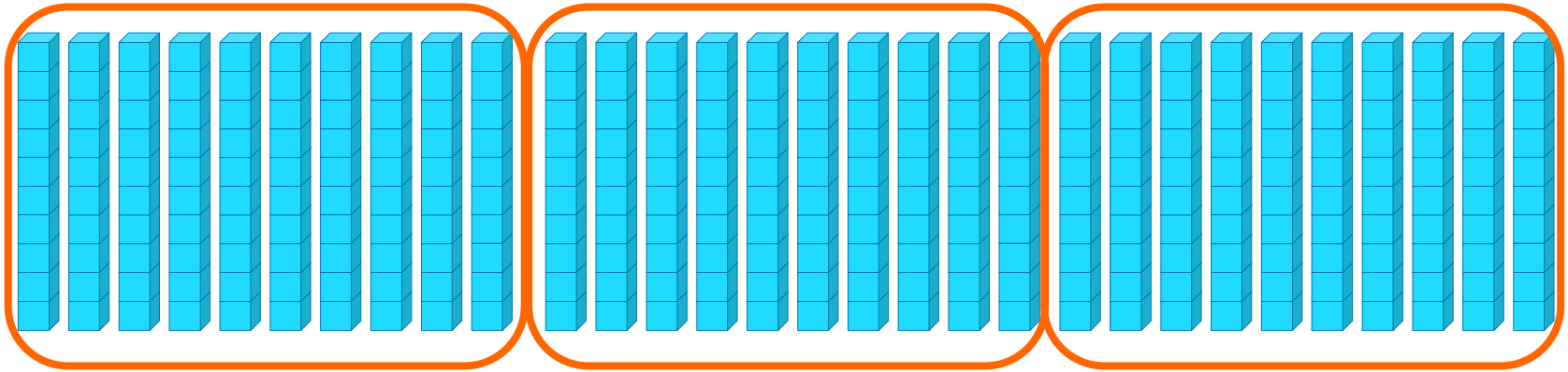

3 hundreds = 30 tens = 300 ones

LEARNZILLION

In this lesson you have learned how to identify equal number of ones, tens, and hundreds by using number models.

LEARNZILLION