NAME DATE PERIOD

Cool Down

Lesson 14: Defining Rotations

Cool Down: What Went Wrong? Rotation

Andre tried to rotate triangle *ABC* 45 degrees counterclockwise. He knows something went wrong because the image doesn't seem to be congruent to the original figure.

1. What is one idea that Andre probably understands about rotations?

2. What is one idea that Andre doesn't understand about rotations?

3. Rotate triangle *ABC* by 45 degrees counterclockwise, avoiding Andre's mistake.

Andre Step 1

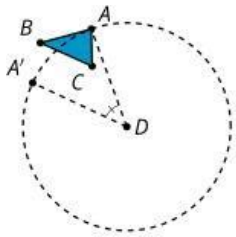

Andre Step 2

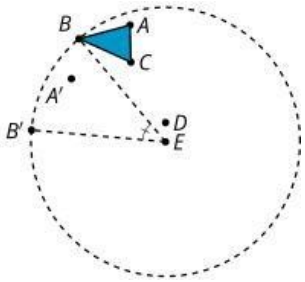

Andre Step 3

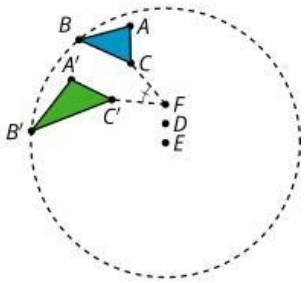

Your Turn

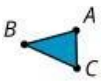

© 2019 by Illustrative Mathematics